Skaičiai nuo 1 iki 9. Suskaičiuok, kiek eilėje nykštukų ir eglučių

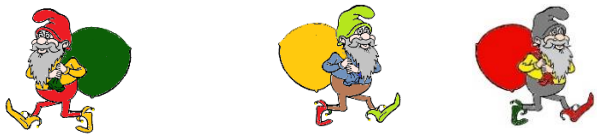	3 6 9 5 1 4
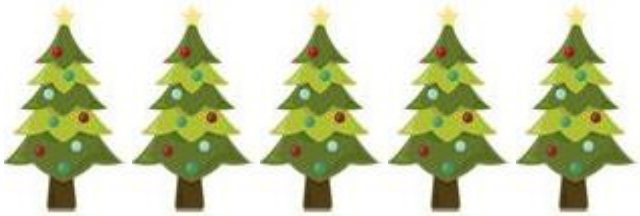	7 5 4 3 2 1
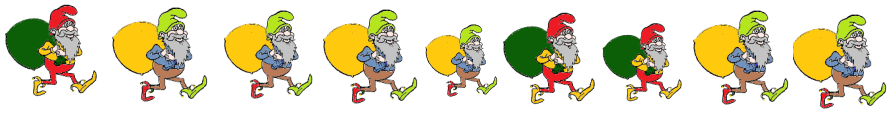	3 6 9 5 1 4
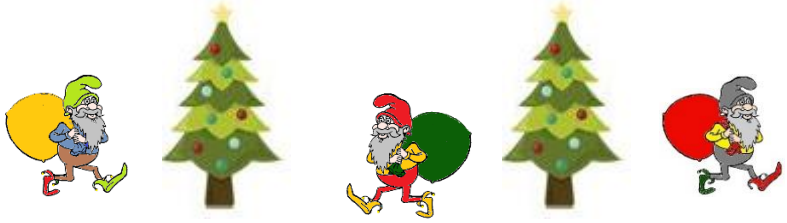	5 2 1 3 7 4
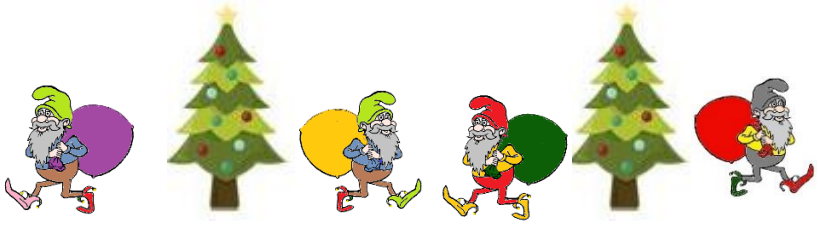	5 2 1 3 6 4
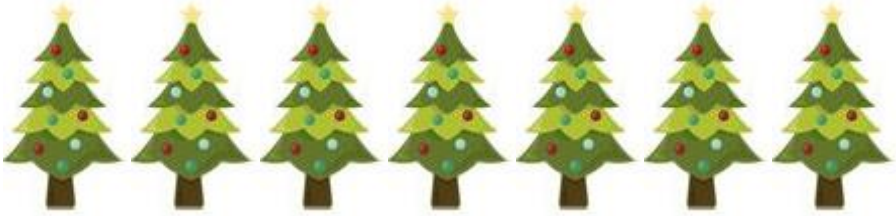	5 7 1 3 6 4
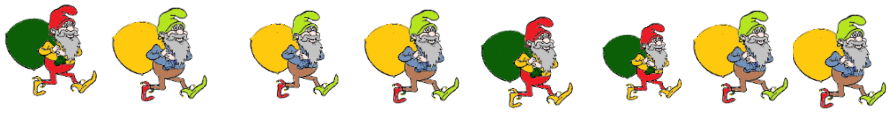	1 6 9 5 8 3

Skaičiai nuo 1 iki 9. Pažymėti, kiek snaigių, burbulų ir sniego senių yra eilėje

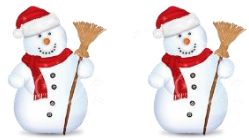	1 6 8 5 2 4
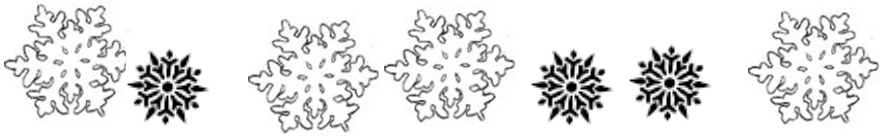	3 6 8 5 7 4
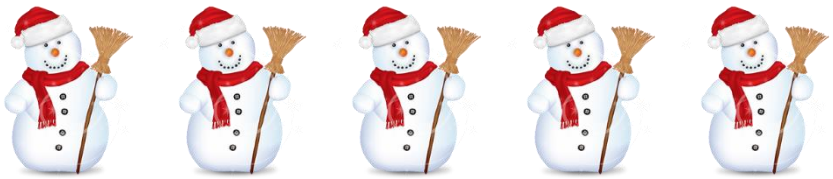	1 5 9 7 3 6
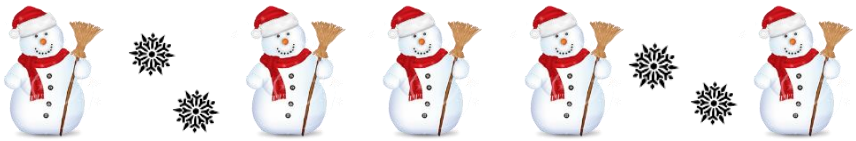	6 4 5 9 3 1
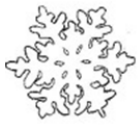	9 7 8 3 1 4
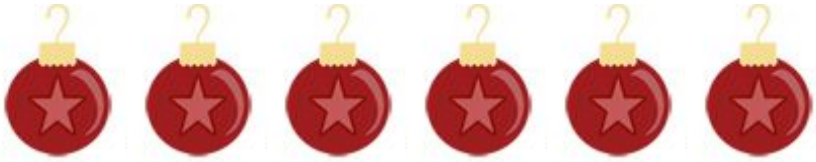	9 3 6 4 8 1
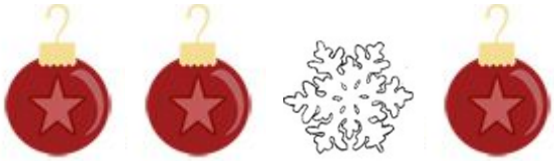	9 3 6 4 8 1
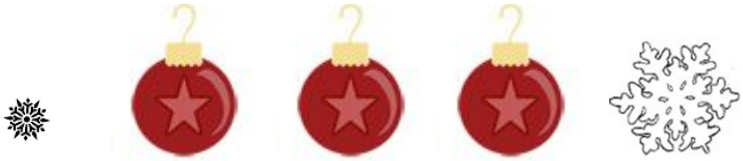	9 3 6 4 5 1
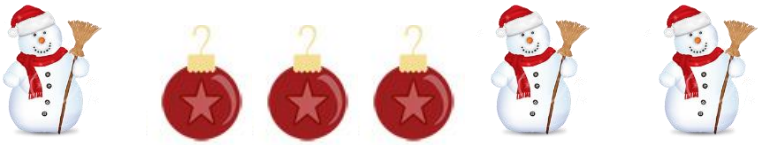	9 3 6 4 7 1

Suskaičiuok ir užrašyk, kiek yra nykštukų ir maišų

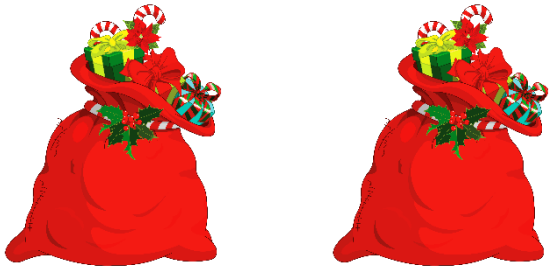	2
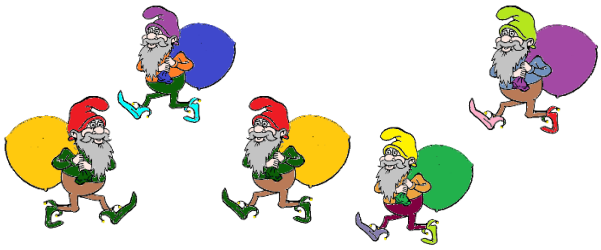	5
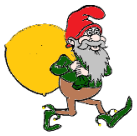	1
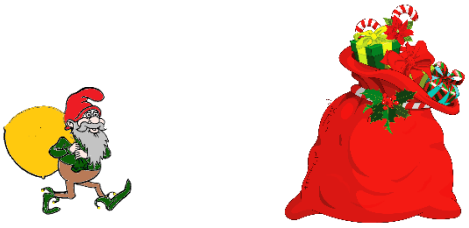	2
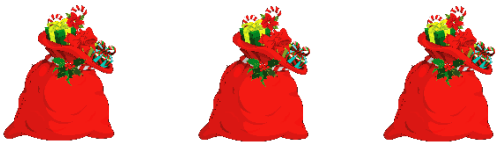	3
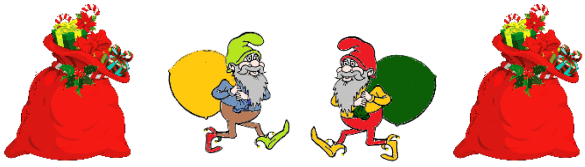	4

Suskaičiuok ir užrašyk, kiek yra nykštukų ir maišų

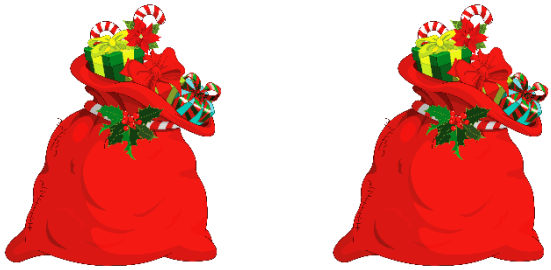	2
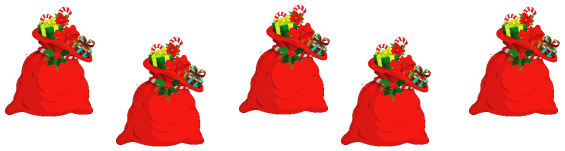	5
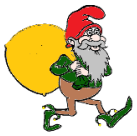	1
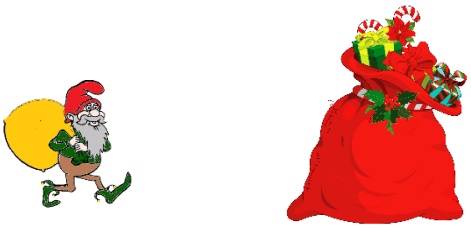	2
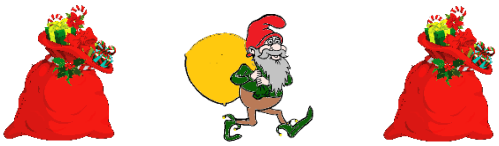	3
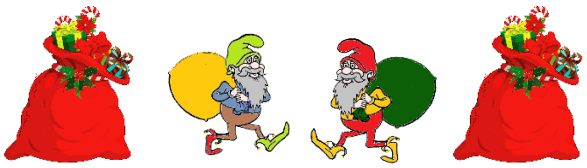	4

Suskaičiuok ir užrašyk, kiek yra burbulų ir lempučių

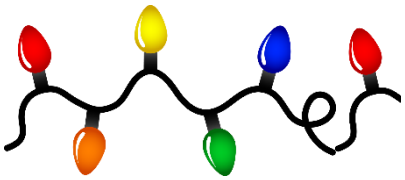	6
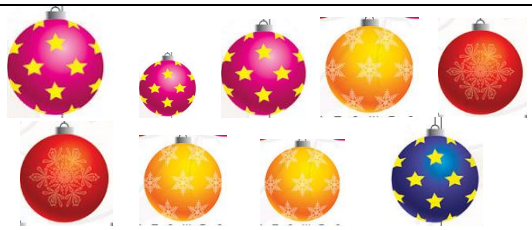	9
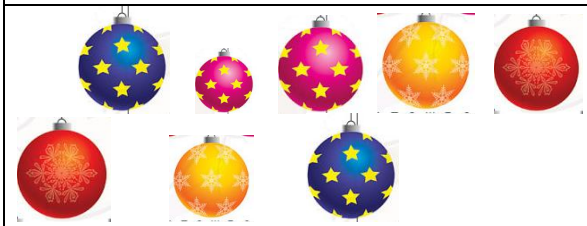	8
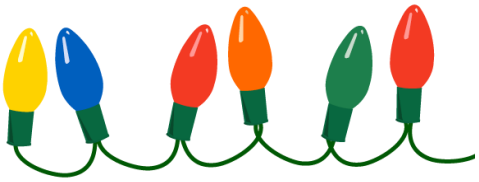	6
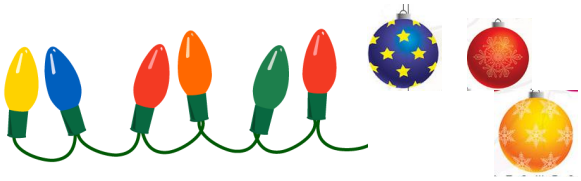	9
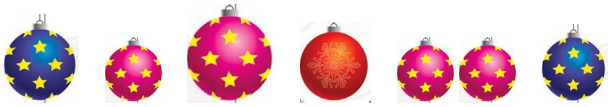	7
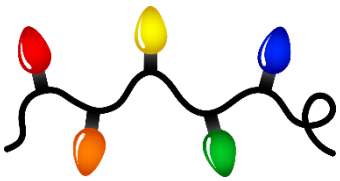	5

Suskaičiuok ir užrašyk, kiek yra burbulų ir lempučių

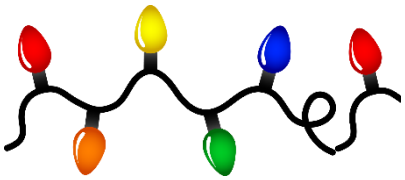	6
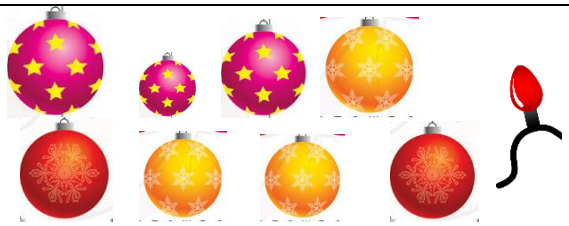	9
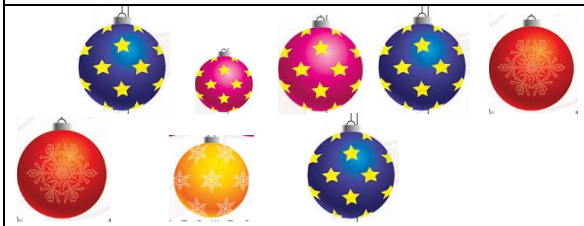	8
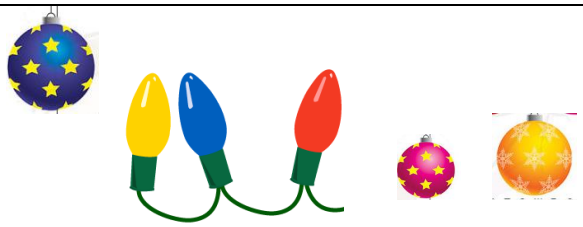	6
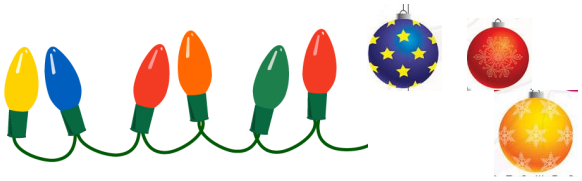	9
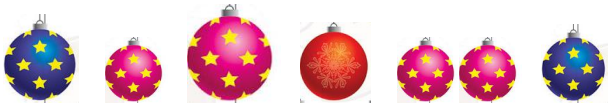	7
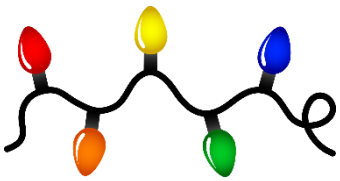	5

Suskaičiuok ir užrašyk, kiek yra burbulų ir lempučių

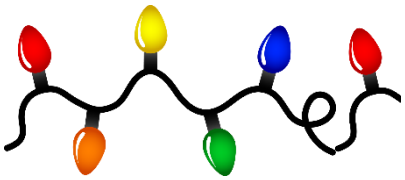	
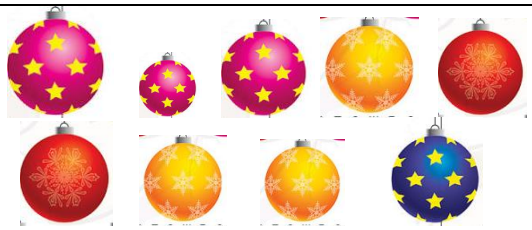	
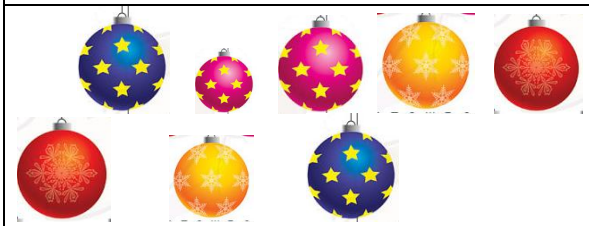	
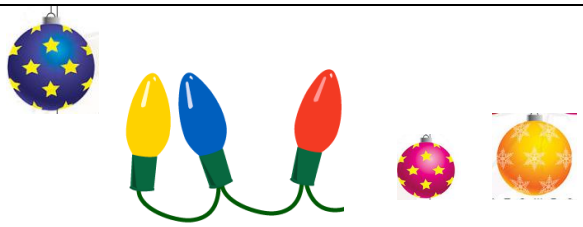	
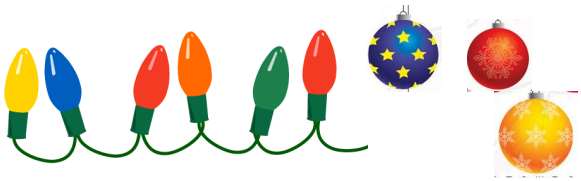	
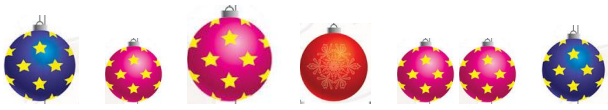	
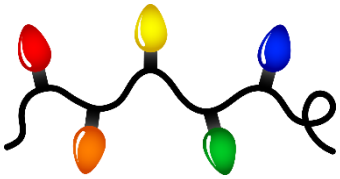	

Suskaičiuok ir užrašyk, kiek yra burbulų ir lempučių

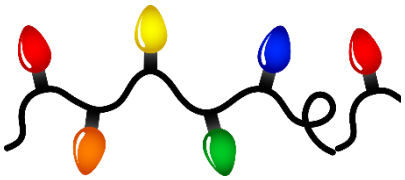	
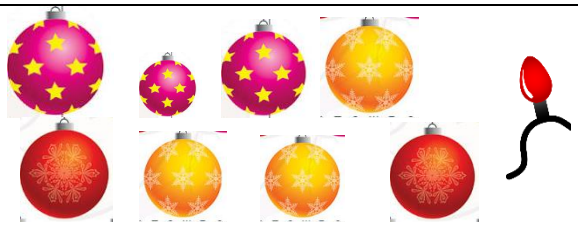	
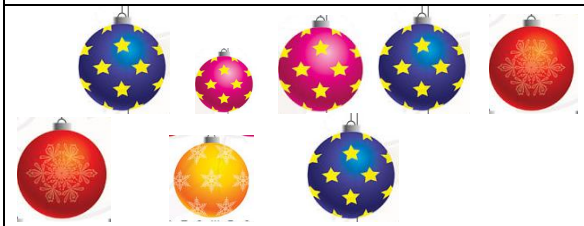	
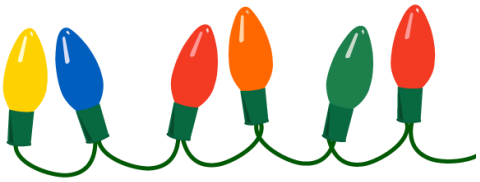	
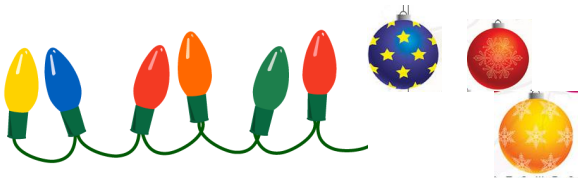	
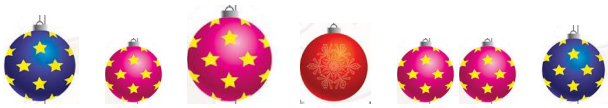	
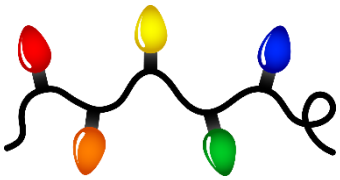	

Sujungti nykštukus ir snaiges su skaičiumi

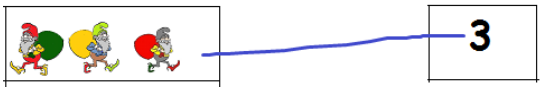

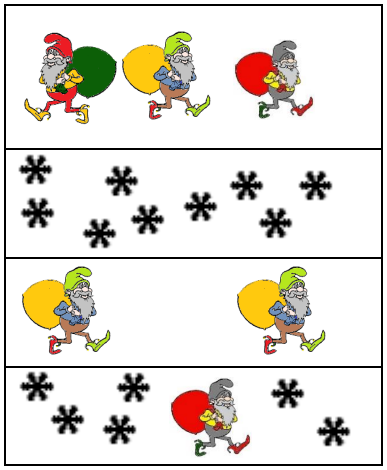

2
7
3
9

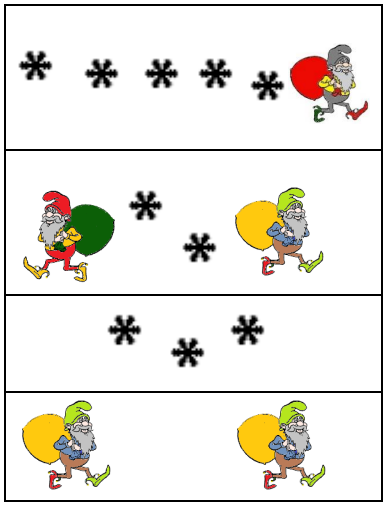

4
3
2
6

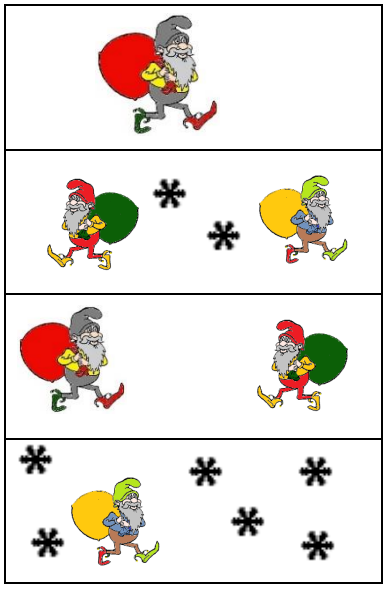

4
1
7
2

Sujungti nykštukus ir snaiges su skaičiumi

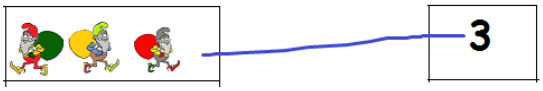

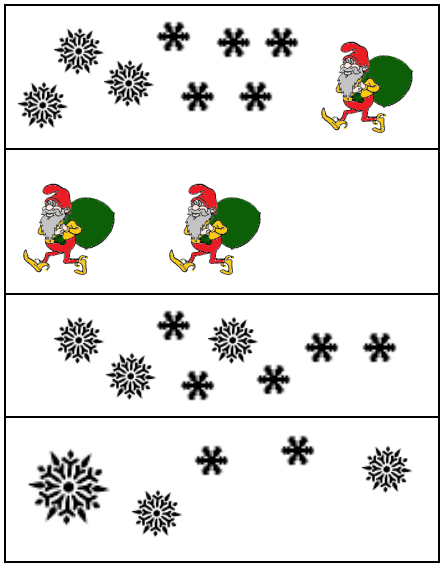

8
5
9
2

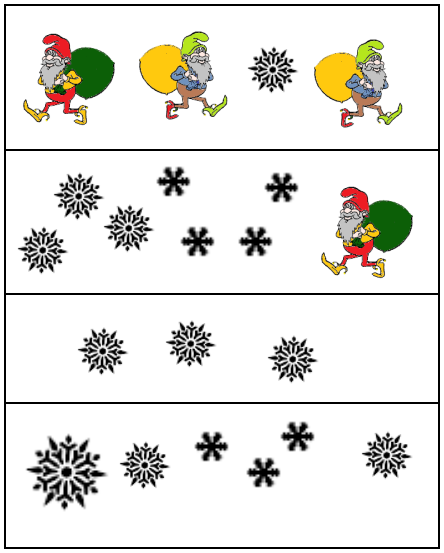

6
4
8
3

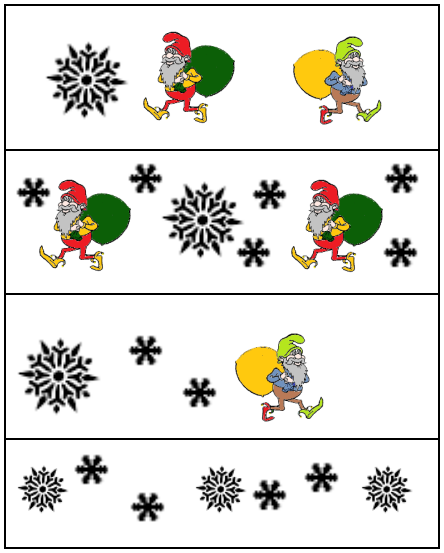

4
7
3
9